OCR
Oxford Cambridge and RSA

Accredited

AS Level Geography
H081/01 Landscape and place
Sample Resource Booklet

Time allowed: 1 hour 45 minutes

INFORMATION FOR CANDIDATES

- The questions tell you which resources you need to use.
- This document consists of **8** pages. Any blank pages are indicated.

INSTRUCTIONS TO EXAMS OFFICER/INVIGILATOR

- Do not send this Resource Booklet for marking, it should be retained in the centre or recycled. Please contact OCR copyright should you wish to re-use this document.

CONTENTS OF RESOURCE BOOKLET

- Fig. 1 – Sediment size of beach material collected on two beaches
- Fig. 2 – Sediment size of material collected from a till sheet and from an outwash plain
- Fig. 3 – Sediment size of material collected from an alluvial fan and from a wadi
- Fig. 4 – An inner city area in the UK
- Fig. 5 – Total government expenditure on education in the UK by region, 2015
- Fig. 6 – An OS map extract of an area in which it is proposed to carry out an AS level geographical investigation

SPECIMEN

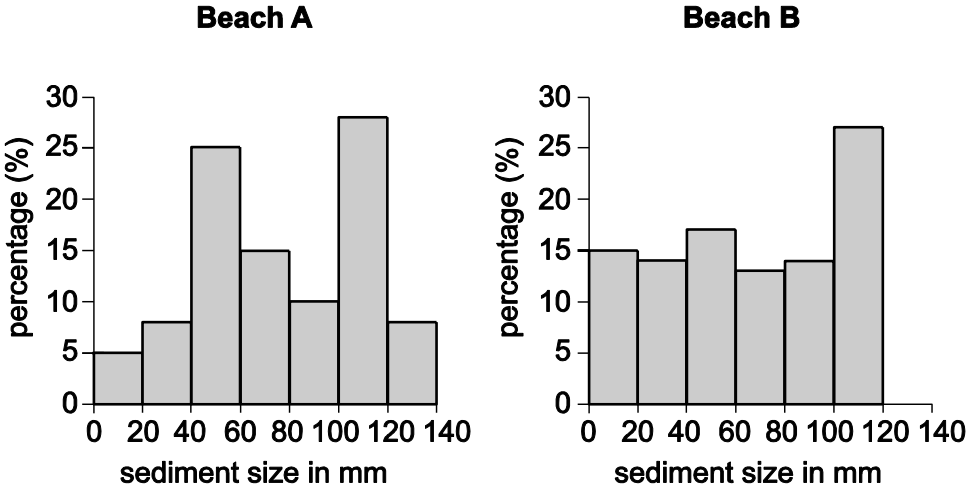

Fig. 1 - Sediment size of beach material collected on two beaches

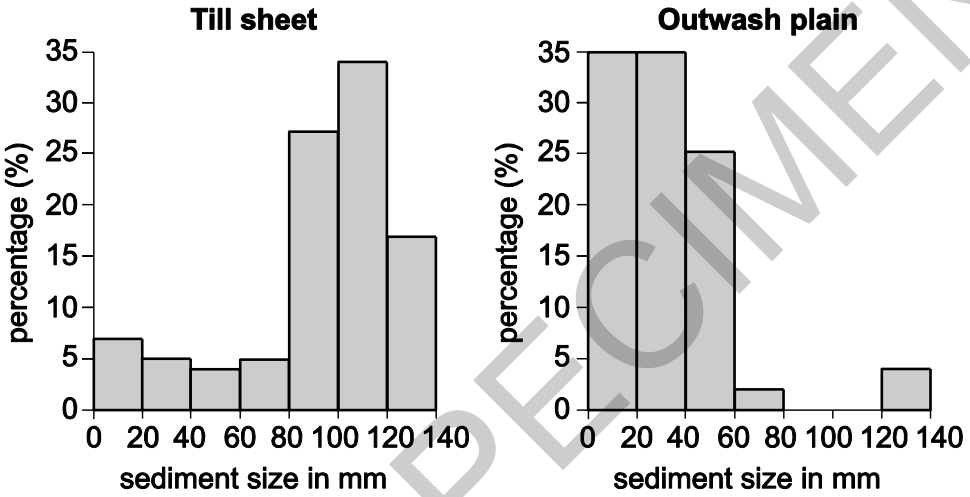

Fig. 2 - Sediment size of material collected from a till sheet and from an outwash plain

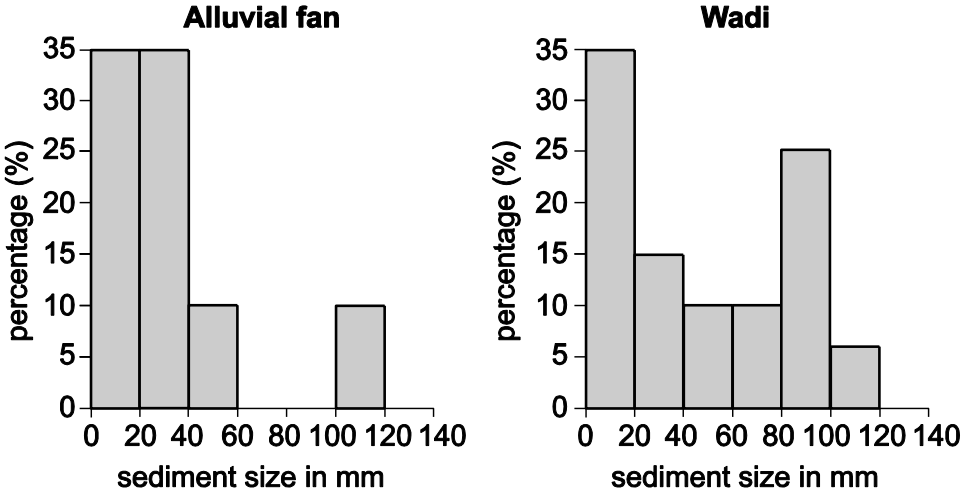

Fig. 3 - Sediment size of material collected from an alluvial fan and from a wadi

SPECIMEN

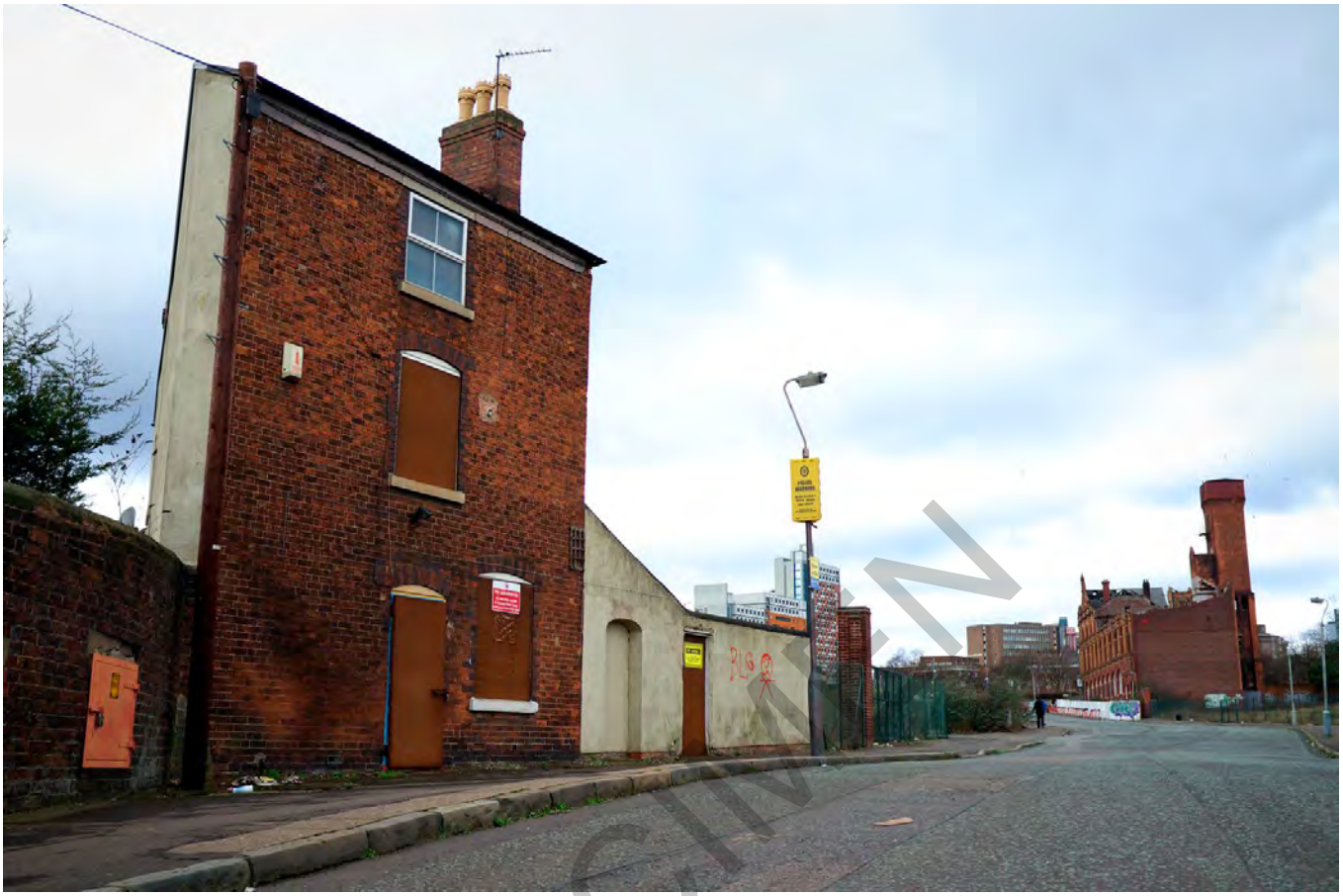

Fig. 4 – An inner city area in the UK

SPECIMEN

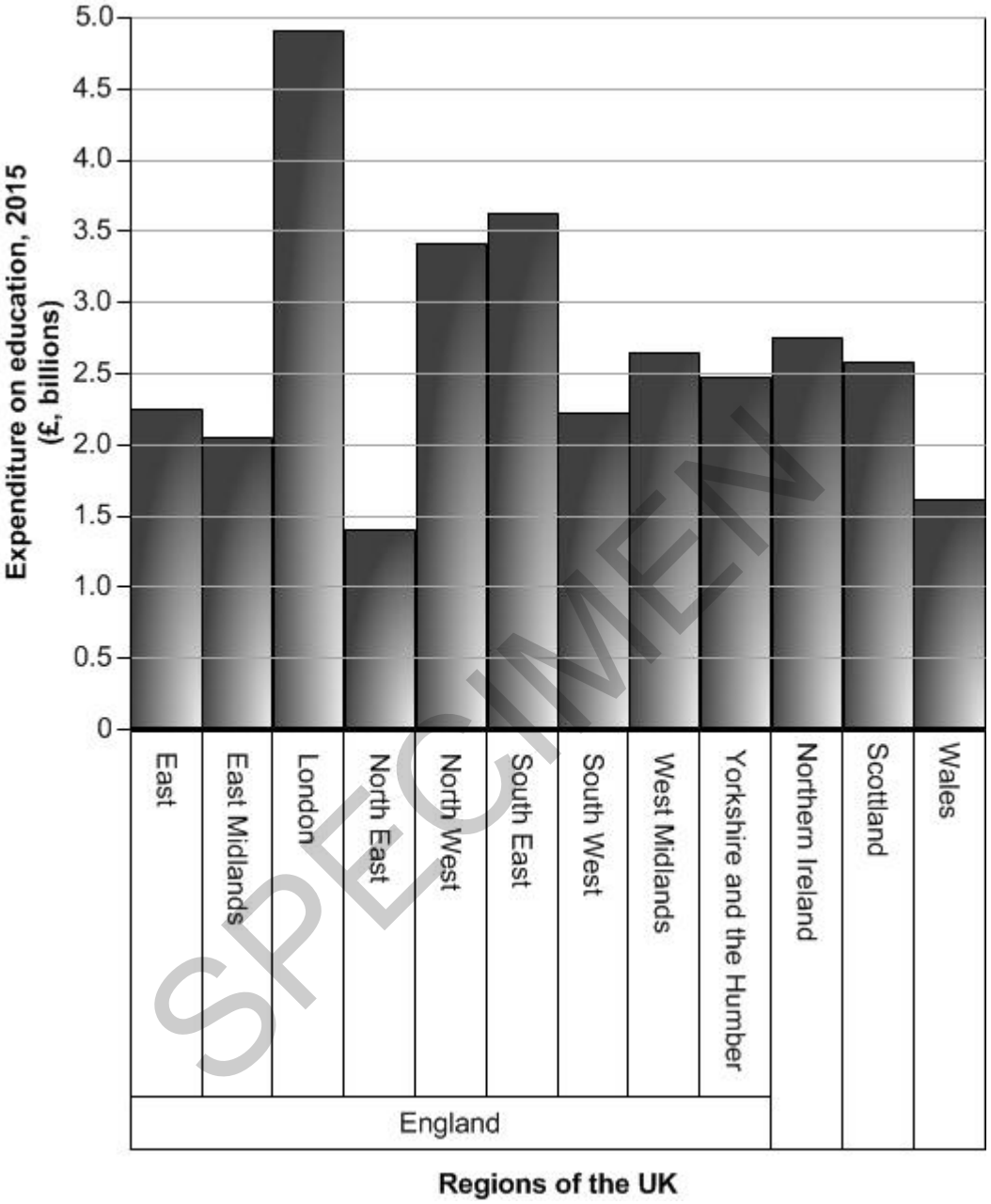

Fig.5 – Total government expenditure on education in the UK by region, 2015.

SPECIMEN

TURN OVER

SPECIMEN

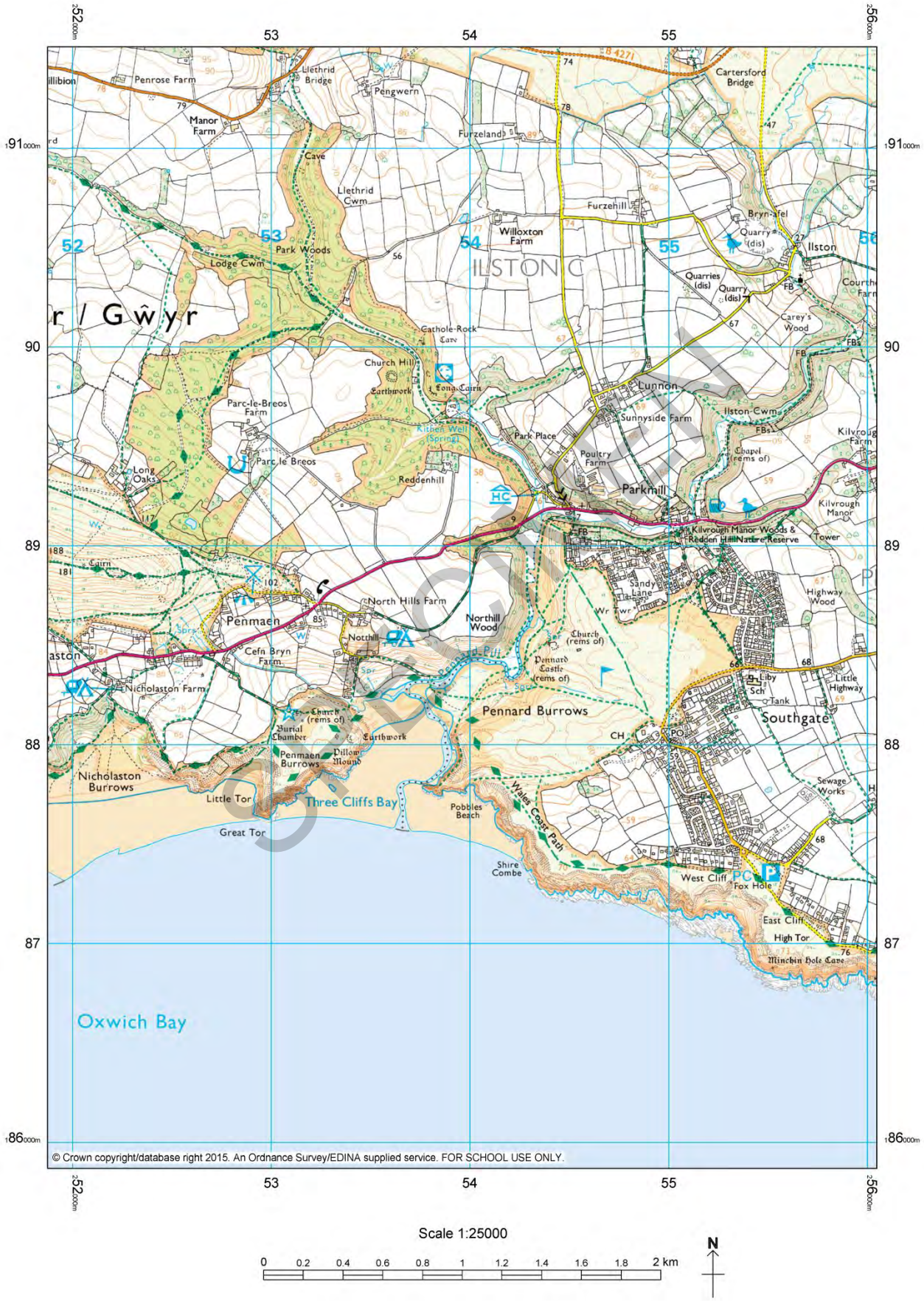

Fig. 6 - An OS map extract of an area in which it is proposed to carry out an AS level geographical investigation

Scale 1:25000

0 0.2 0.4 0.6 0.8 1 1.2 1.4 1.6 1.8 2 km

N

Key to **Fig. 6** OS map extract

Ordnance Survey

OS Landranger / 1:50 000 Scale Colour Raster

Communications

ROADS AND PATHS | VOIES DE COMMUNICATION | STRASSEN UND WEGE

Service area — M1 — Elevated
Junction number 1 — En Viaduc / Erhöht

Not necessarily rights of way

Motorway (dual carriageway)
Autoroute (chaussées séparées) avec aire de service et échangeur numérotés
Autobahn (zweibahnig) mit Servicestation und Anschlussstelle sowie Nummer der Anschlussstelle

Unfenced — Dual carriageway — A 470
Chaussées séparées
Zweibahnige Strasse

Primary Route
Itinéraire principal
Fernstrasse

Primary routes form a network of recommended through routes which complement the motorway system

Sans clôture — Footbridge — A 493
Passerelle
Fussgängerbrücke

Main road
Route principale
Hauptstrasse

Road under construction
Route en construction
Strasse im Bau

Nicht eingezäunt — B 4519

Secondary road
Route secondaire
Nebenstrasse

A 855 — B 885

Narrow road with passing places
Route étroite avec voies de dépassement
Enge Strasse mit Ausweichstellen

Bridge
Pont
Brücke

Road generally more than 4m wide
Route généralement de plus de 4m de largeur
Strasse, im allg.über 4m breit

Road generally less than 4m wide
Route généralement de moins de 4m de largeur
Strasse, im allg.unter 4m breit

Other road, drive or track
Autre route, allée ou sentier
Sonstige Strasse, Zufahrt oder Feldweg

Path — Sentier — Fussweg

Gradient: steeper than 20% (1 in 5), 14% to 20% (1 in 7 to 1 in 5)
Pente: Supérieure à 20% (1 pour 5), 14% à 20% (1 pour 7 à 1 pour 5)
Steigung über 20%, 14% bis 20%

Gates — Barrières — Schranken
Road tunnel — Tunnel routier — Strassentunnel

Ferry P — Ferry V
Ferry (passenger) — Bac pour piétons — Personenfähre
Ferry (vehicle) — Bac pour véhicules — Autofähre

General Information

LAND FEATURES

Cutting, embankment
Electricity transmission line (pylons shown at standard spacing)
Pipe line (arrow indicates direction of flow)
Buildings
Important building (selected)
Bus or coach station
Glass Structure
Heliport
Current or former place of worship: with tower / with spire, minaret or dome
Place of worship
Triangulation pillar
Mast
Wind pump, wind turbine
Windmill with or without sails
Graticule intersection at 5' intervals

Landfill site or slag/spoil heap
Coniferous wood
Non-coniferous wood
Mixed wood
Orchard
Park or ornamental ground
Forestry Commission land
National Trust-always open
National Trust-limited access, observe local signs
National Trust for Scotland - always open
National Trust for Scotland - limited access, observe local signs

WATER FEATURES — Contour values in lakes are in metres

Marsh or salting
Towpath — Lock — Slopes — Cliff — High water mark
Aqueduct — Canal — Ford — Flat rock — Low water mark
Weir — Normal tidal limit — Sand Dunes — Lighthouse (in use) — Beacon
Lake — Footbridge — Bridge — Lighthouse (disused) — Shingle
Canal (dry) — Mud

HEIGHTS

Contours are at 10 metres vertical interval
144 Heights are to the nearest metre above mean sea level

Surface heights are to the nearest metre above mean sea level. Where two heights are shown, the first is the height of the natural ground in the location of the triangulation pillar, and the second (in brackets) to a separate point which is the highest natural summit.

ABBREVIATIONS — See our website for full list

CH	Clubhouse	CG	Cattle grid
PH	Public house	P	Post office
PC	Public convenience (in rural area)	MP	Milepost
TH	Town hall, Guildhall or equivalent	MS	Milestone

ARCHAEOLOGICAL AND HISTORICAL INFORMATION

Site of antiquity — Roman — Battlefield (with date)
Visible earthwork — Non-Roman

Information provided by English Heritage for England and the Royal Commissions on the Ancient and Historical Monuments for Scotland and Wales

ROCK FEATURES

Outcrop — Cliff — Scree

Tourist Information

TOURIST INFORMATION | RENSEIGNEMENTS TOURISTIQUES | TOURISTENINFORMATION

Viewpoint
Point de vue
Aussichtspunkt

Visitor centre
Centre pour visiteurs
Besucherzentrum

Walks / Trails
Promenades
Wanderwege

Nature reserve
Réserve naturelle
Naturschutzgebiet

Parking
Parking
Parkplatz

Youth hostel
Auberge de jeunesse
Jugendherberge

Golf course or links
Terrain de golf
Golfplatz

Garden
Jardin
Garten

Camp site/caravan site
Terrain de camping/Terrain pour caravanes
Campingplatz/Wohnwagenplatz

Selected places of tourist interest
Endroits d'un intérêt touristique particulier
Ausgewählter Platz von touristischem Interesse

Information centre, all year / seasonal
Office de tourisme, ouvert toute l'année / en saison
Informationsbüro, ganzjährig / saisonal

Picnic site
Emplacement de pique-nique
Picknickplatz

Park & Ride, all year / seasonal
Parking et navette, ouvert toute l'année / en saison
Park & Ride, ganzjährig / saisonal

Telephone, public / roadside assistance
Téléphone, public/ borne d'appel d'urgence
Telefon, öffentlich / Notrufsäule

Recreation / leisure / sports centre
Centre de détente / loisirs / sports
Erholungs- / Freizeit- / Sportzentrum

World Heritage site/area
Site du Patrimoine Mondial
Welterbestätte

SPECIMEN

BLANK PAGE

SPECIMEN

Copyright Information:

Fig. 4: © Phil Willis / Alamy Stock Photo. www.alamy.com

Fig. 5: From Open Knowledge Foundation, accessed Nov 2015, reproduced under licensed under a Creative Commons Attribution 4.0 International License.. http://wheredoesmymoneygo.org/

Fig. 6: *Ordnance Survey Map Extract* © Crown copyright (2015), Ordnance Survey (GV-157636)

OCR is committed to seeking permission to reproduce all third-party content that it uses in the assessment materials. OCR has attempted to identify and contact all copyright holders whose work is used in this paper. To avoid the issue of disclosure of answer-related information to candidates, all copyright acknowledgements are reproduced in the OCR Copyright Acknowledgements booklet. This is produced for each series of examinations and is freely available to download from our public website (www.ocr.org.uk) after the live examination series.

If OCR has unwittingly failed to correctly acknowledge or clear any third-party content in this assessment material, OCR will be happy to correct its mistake at the earliest possible opportunity.

For queries or further information please contact the Copyright Team, First Floor, 9 Hills Road, Cambridge CB2 1GE.

OCR is part of the Cambridge Assessment Group; Cambridge Assessment is the brand name of University of Cambridge Local Examinations Syndicate (UCLES), which is itself a department of the University of Cambridge.